écris

Addition 3

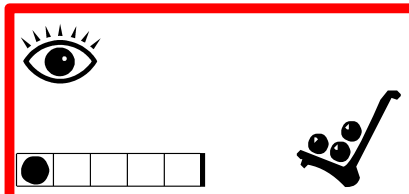

1 + 3 = 4

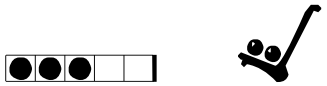

.....+ .....= .....

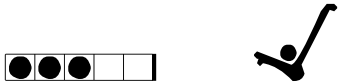

.....+ .....= .....

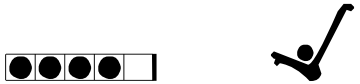

.....+ .....= .....

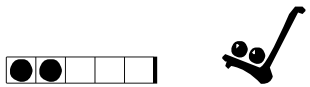

.....+ .....= .....

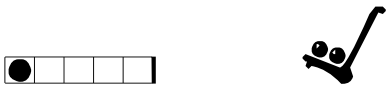

.....+ .....= .....

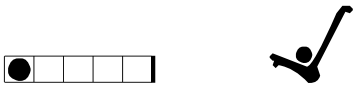

.....+ .....= .....

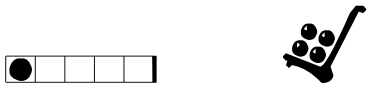

.....+ .....= .....

compte

Addition 4

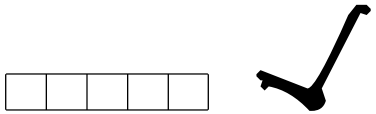

2 + 3 = . . .

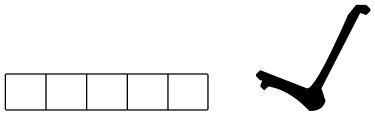

2 + 2 = . . .

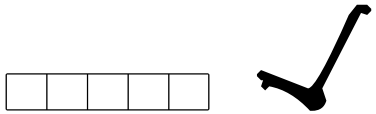

3 + 1 = . . .

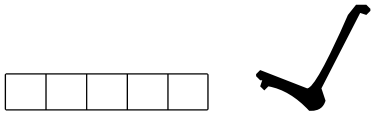

1 + 4 = . . .

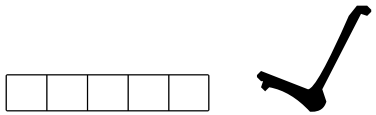

3 + 2 = . . .

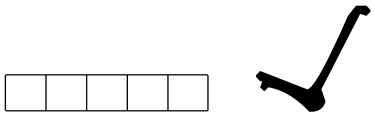

1 + 2 = . . .

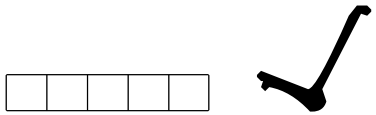

1 + 1 = . . .

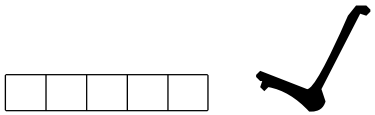

4 + 1 = . . .